Find the value of x, give your answers to 1d.p

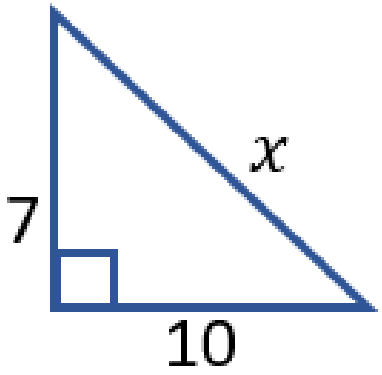

Find the value of x, give your answers to 1d.p

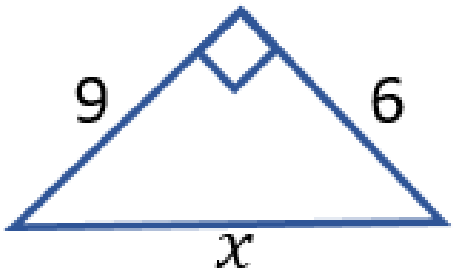

Find the value of x, give your answers to 1d.p

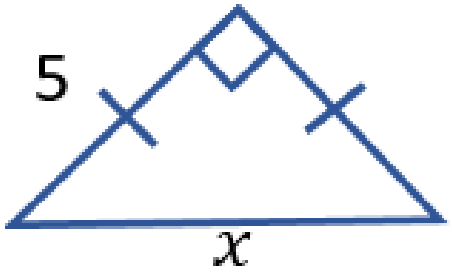

Find the value of x, give your answers to 1d.p

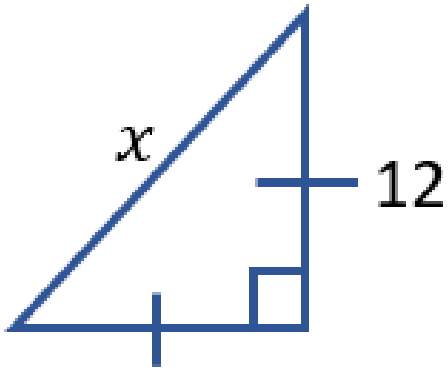

Find the value of x, give your answers to 1d.p

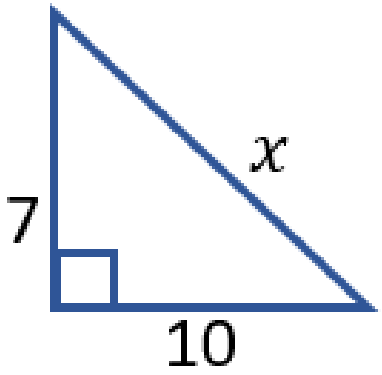

$x = 12.2$

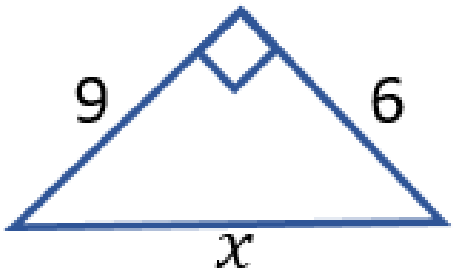

Find the value of x, give your answers to 1d.p

$x = 10.8$

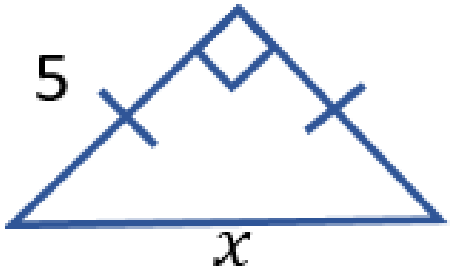

Find the value of x, give your answers to 1d.p

$x = 7.1$

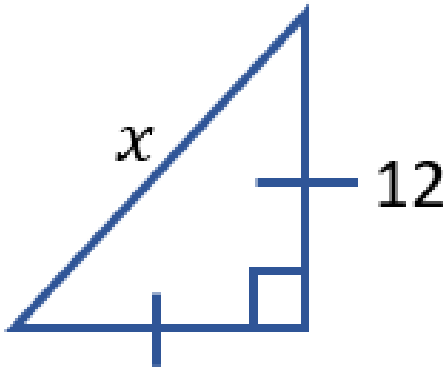

Find the value of x, give your answers to 1d.p

$x = 17.0$